Name:_____

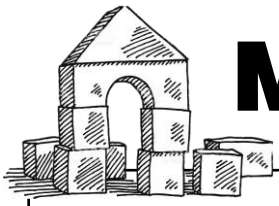

My Tower of Shapes

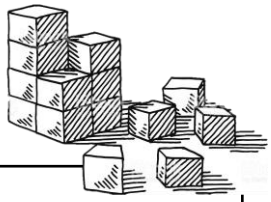

Solids	How many solids are in your tower?	Draw a picture of your tower.
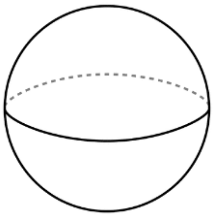 sphere		
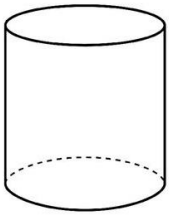 cylinder		
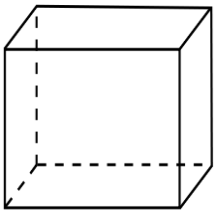 cube		
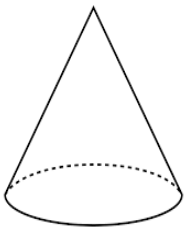 cone		
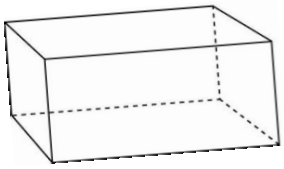 rectangular prism		